Add and subtract 2-digit and 3-digit numbers – not crossing 10 or 100

1 Work out the additions.

a)

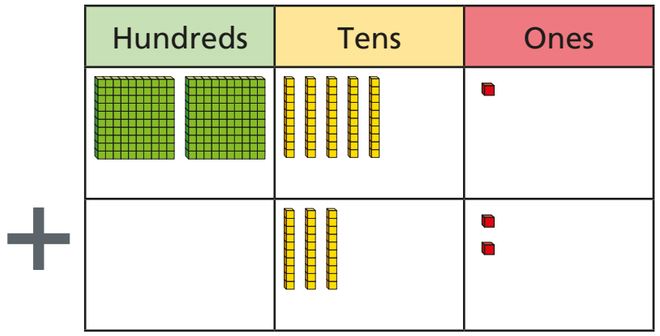

		H	T	O	
		2	5	1	
	+		3	2	

b)

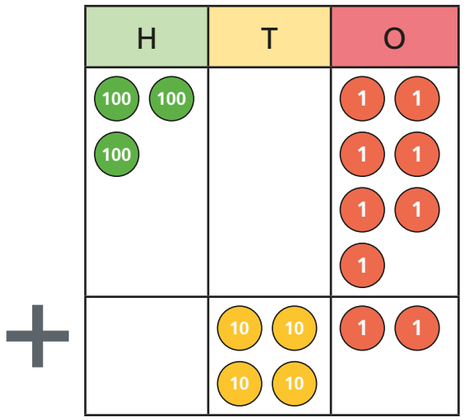

		H	T	O	
		3	0	7	
	+		4	2	

c)

		H	T	O	
		2	3	7	
	+		5	1	

d)

		H	T	O	
		7	5	2	
	+		3	7	

2 Work out these subtractions.

a)

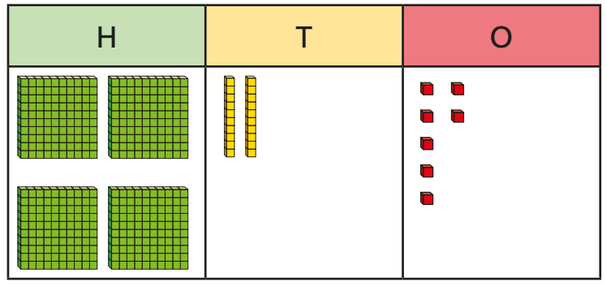

		H	T	O	
		4	2	7	
	–		1	5	

b)

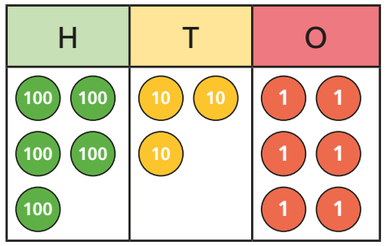

		H	T	O	
		5	3	6	
	–		3	5	

c)

		H	T	O	
		7	8	5	
	–		5	2	

d)

		H	T	O	
		9	8	5	
	–		7	2	

3 Complete the additions.

a) £69 + £220 = £ ☐

b) 314 + 42 + 23 = ☐

© White Rose Maths 2019

4

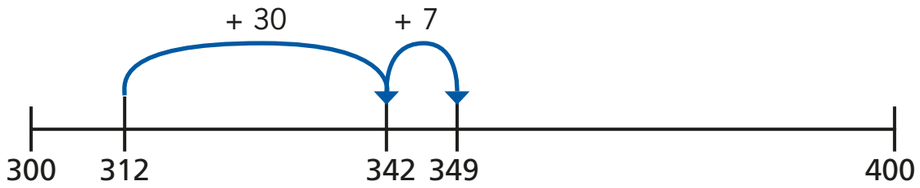

a) Eva uses a number line to work out 312 + 37

What has Eva done? Talk to a partner.

b)

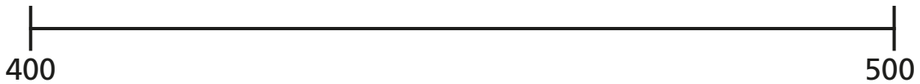

Use the number line to work out 425 + 63

c)

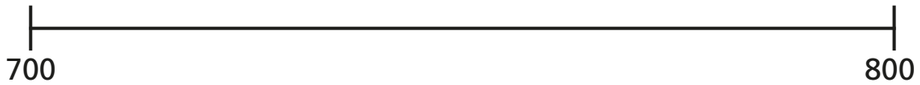

Use the number line to work out 774 – 62

5

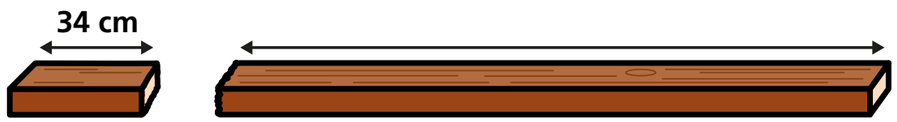

Esther has a piece of wood 255 cm long.

She cuts it into 2 pieces.

One piece is 34 cm long.

How long is the other piece?

6

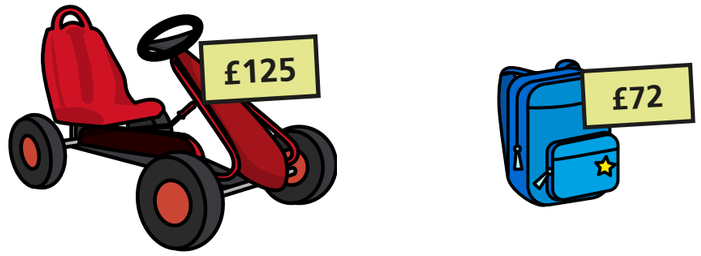

Filip wants to buy these two items.

He has £200

Does he have enough money? _____

How do you know? Talk to a partner.

7 Use the digit cards to make each calculation correct.

1	3	6	7	9

	H	T	O
+			
	9	9	8

	H	T	O
+			
	9	8	9

	H	T	O
–			
	1	6	1

	H	T	O
–			
	6	2	2

© White Rose Maths 2019