Numbers to 1,000

1

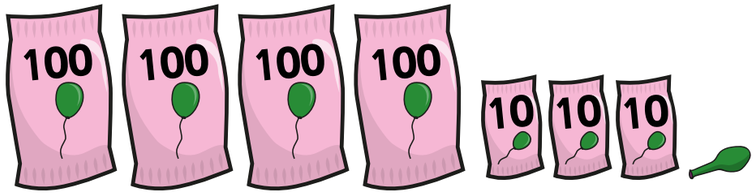

How many balloons are there?

There are ☐ balloons.

2 How many sweets are there?

a)

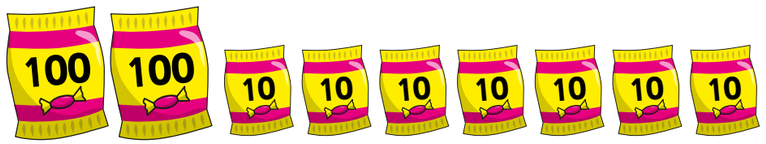

There are ☐ sweets.

b)

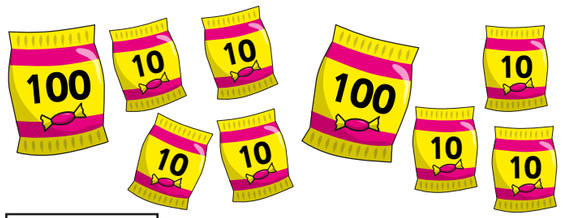

There are ☐ sweets.

c) What is the same and what is different about a) and b)?
Talk to a partner about your answer.

3

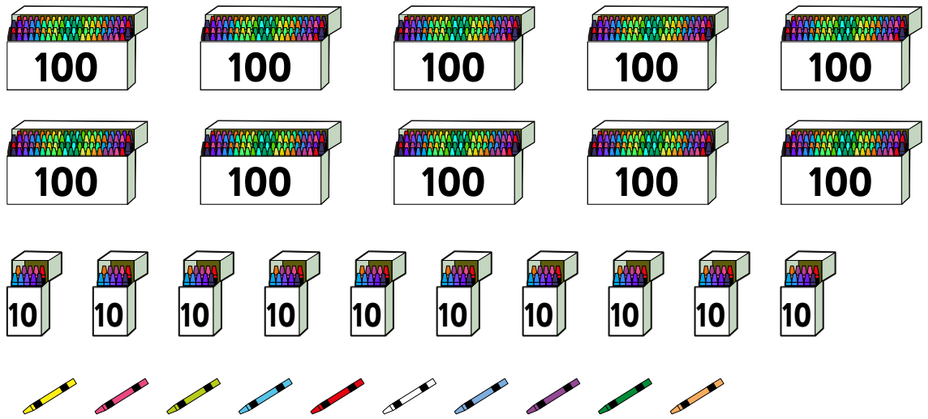

Circle 316 crayons.

4 What numbers are represented?

a)

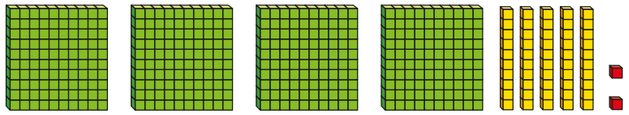

☐

b)

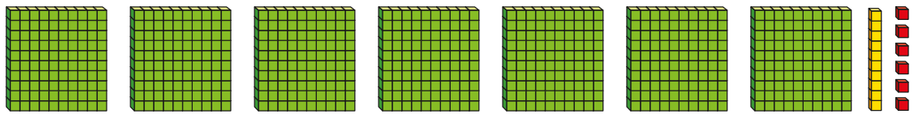

☐

5 Use base 10 to make these numbers.

a) 426 **b)** 922 **c)** 307

Are your answers the same as your partner's answers?

© White Rose Maths 2019

6

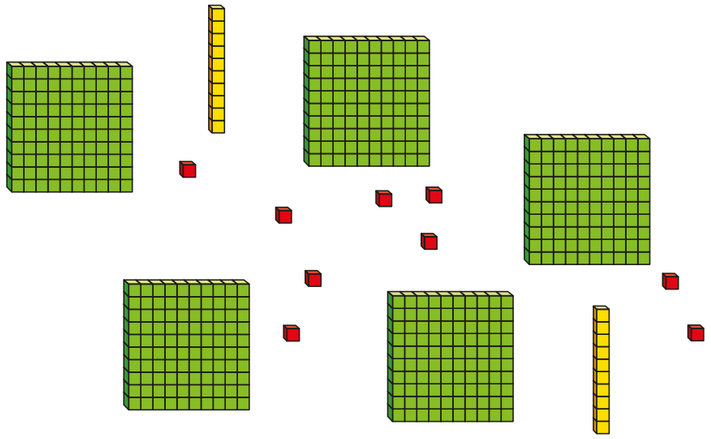

What number has Alex made?

Alex has made ☐

7

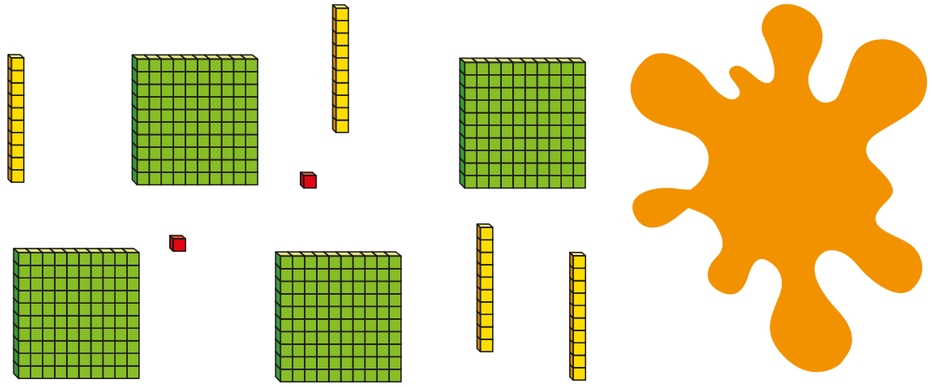

Dexter is making the number 573 with base 10

Draw the missing pieces of base 10

8

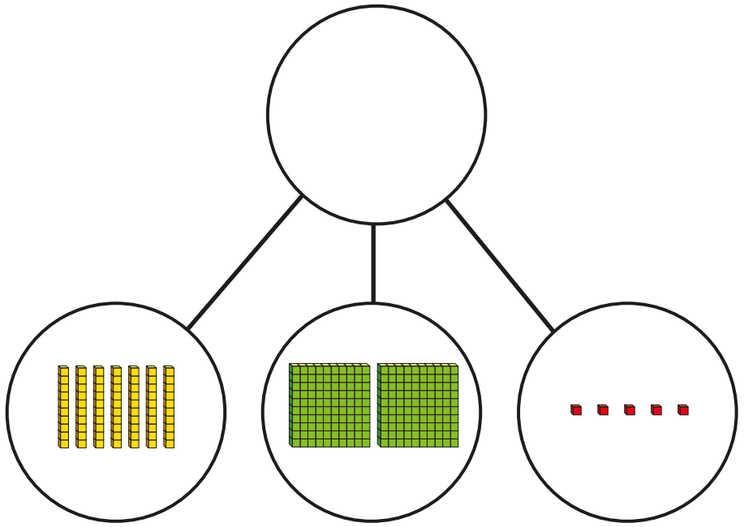

Write a numeral to complete the part-whole model.

9

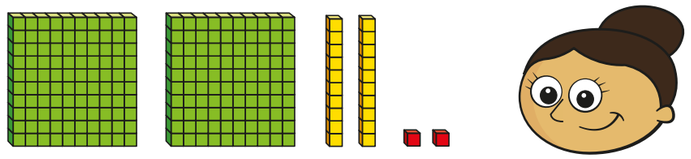

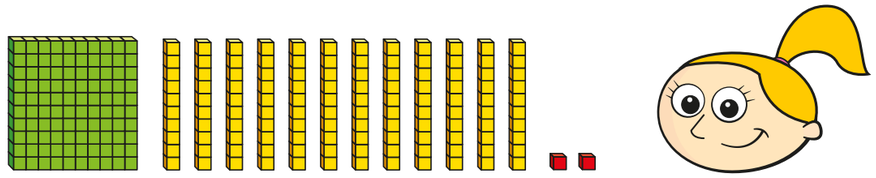

Dora and Eva have each made a number.

Dora and Eva have made the same number.

Is this true or false? _____

How do you know?

© White Rose Maths 2019