Introduce <, > and =

1

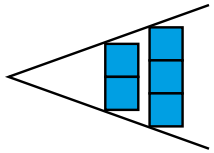

The picture shows that 2 is less than 3

2 < 3

Draw a picture to show that 1 is less than 3

Write <, > or = in the circle. 1 ◯ 3

2

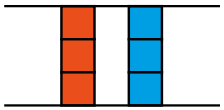

The picture shows that 3 is equal to 3

3 = 3

Draw a picture to show that 4 is equal to 4

Write <, > or = in the circle. 4 ◯ 4

3

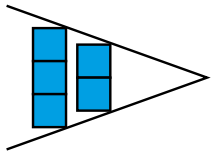

The picture shows that 3 is greater than 2

3 > 2

Draw a picture to show that 4 is greater than 3

Write <, > or = in the circle. 4 ◯ 3

4 Write <, > or = in each circle.

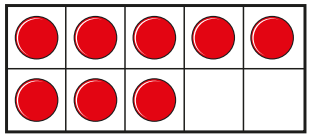

◯

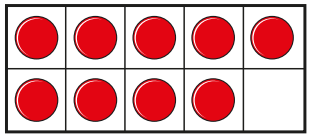

five ◯

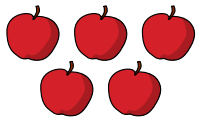

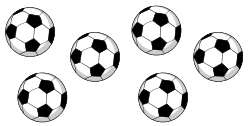

◯

7

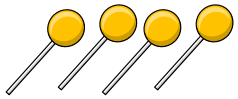

◯

zero